worksheetspack

Fractions

Grade 3 Math

Name:

Date:

Finding halves of numbers

Share equally into two groups. Then find the number of objects in each group.

(a)

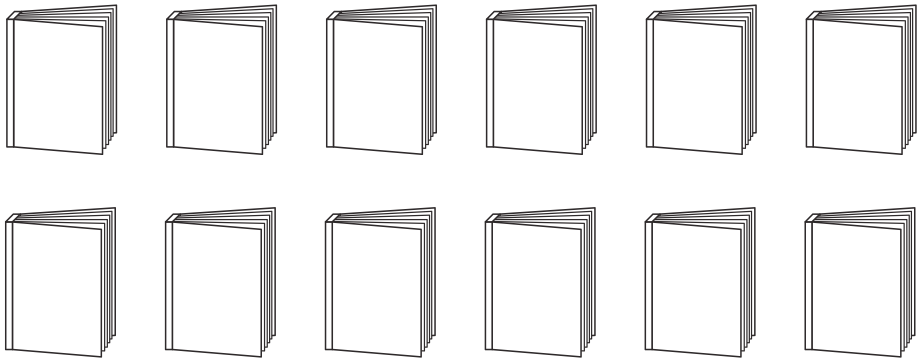

(b)

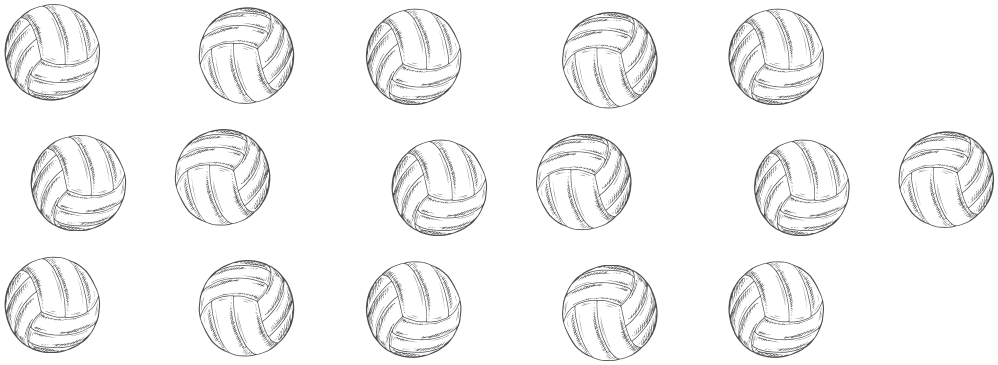

(c)

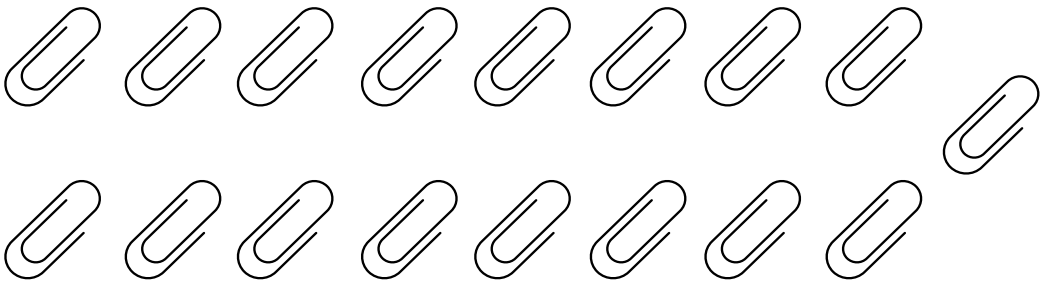

worksheetspack

Fractions

Grade 3 Math

Name:

Date:

Finding halves of numbers

Share equally into two groups. Then find the number of objects in each group.

(a)

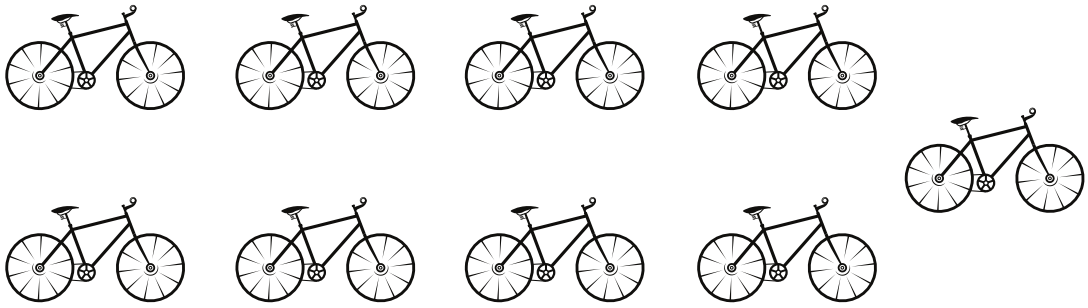

(b)

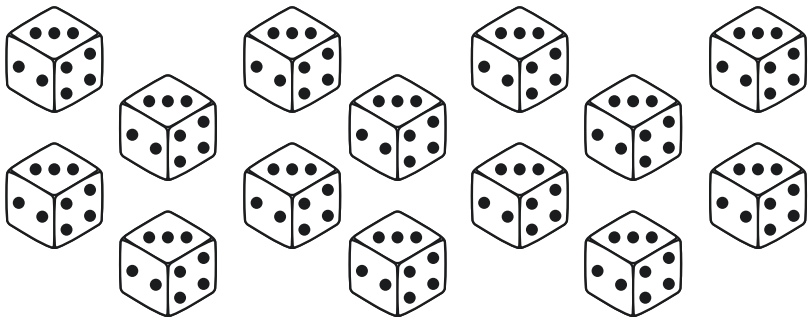

(c)

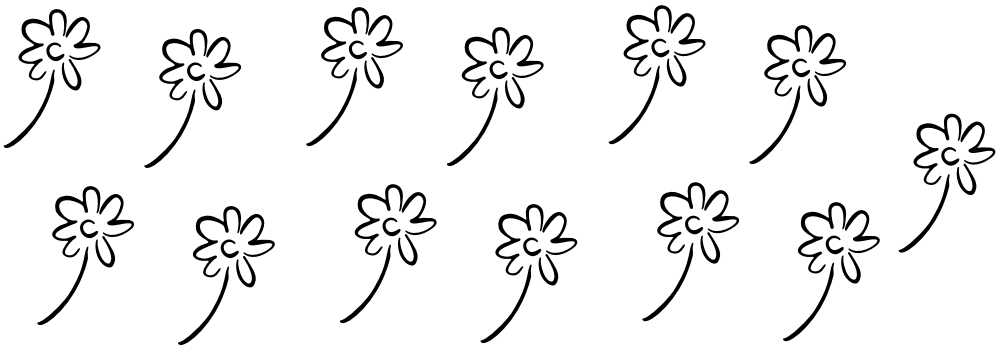