worksheetspack

Count by 5

worksheetspack

Name:

Date:

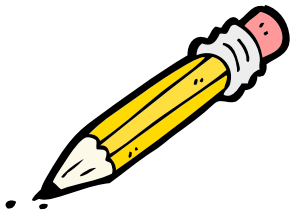

Write the missing numbers.

5 10	20	25	35
45	55 60		80
90	95	110	
	140		155 160
165	175		200

www.worksheetspack.com

worksheetspack

Count by 5

worksheetspack

Name:

Date:

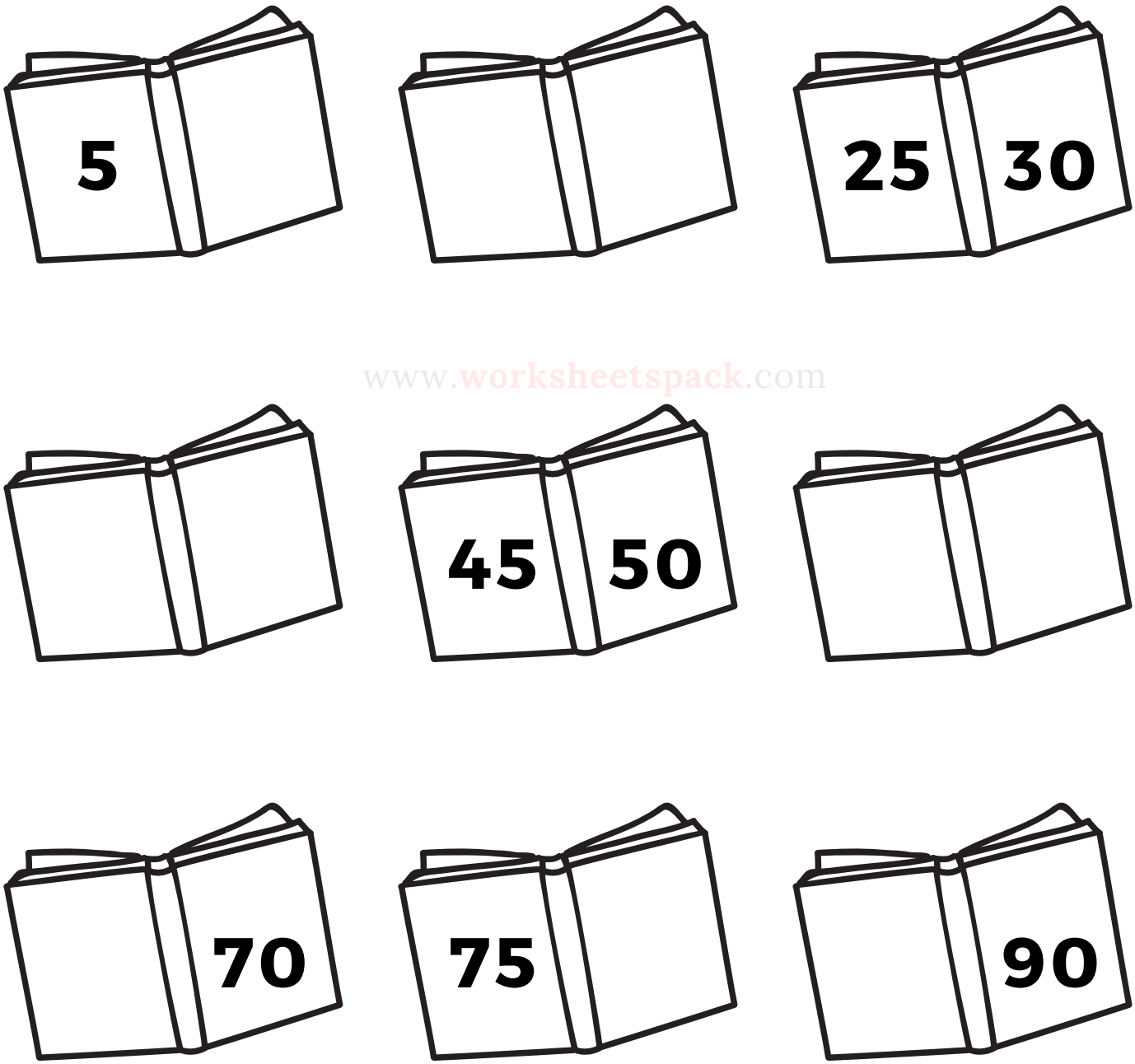

Write the missing numbers.

www.worksheetspack.com